Name _____ Date _____ Class _____

LESSON 8-4

Technology Lab Recording Sheet p. 555

Use a Graph to Factor Polynomials

Try This

Graph each trinomial and use the graph to predict the factors. Then factor each trinomial using algebra.

1. $x^2 - x - 2$

Graph	Algebra
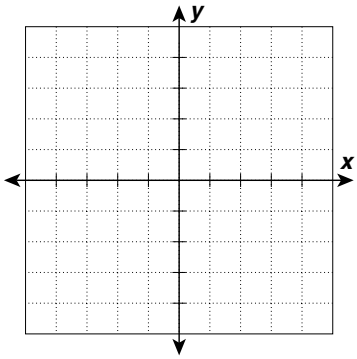	

2. $x^2 + 5x + 6$

Graph	Algebra
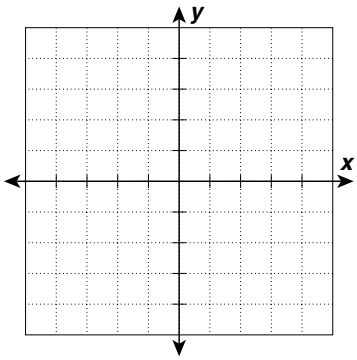	

3. $x^2 + x - 12$

Graph	Algebra
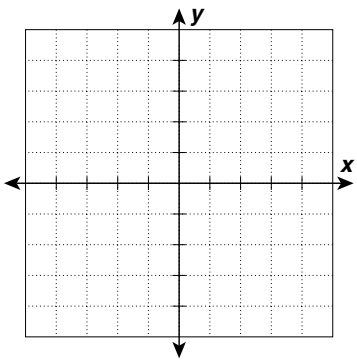	

Copyright © by Holt, Rinehart and Winston.
All rights reserved.

Name _____ Date _____ Class _____

LESSON 8-4

Technology Lab Recording Sheet

Use a Graph to Factor Polynomials continued

4. $x^2 + 12x - 64$

Graph	Algebra
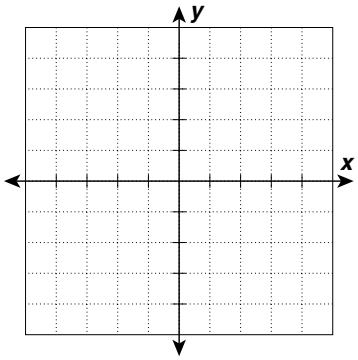	

5. $x^2 + 4x - 5$

Graph	Algebra
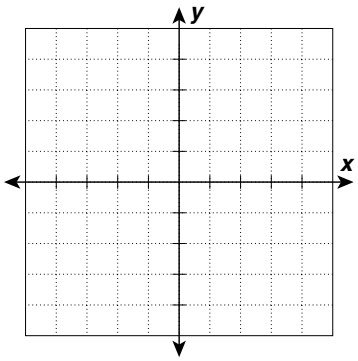	

6. $3x^2 + 16x - 12$

Graph	Algebra
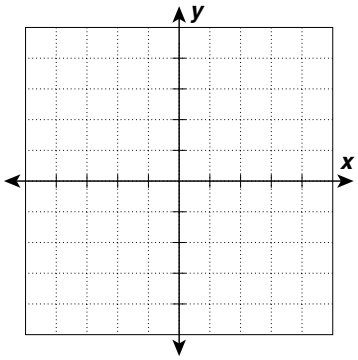	

Copyright © by Holt, Rinehart and Winston.
All rights reserved.